Übung 10 Name: _____

What's the time? – quarter hours

a quarter to = Viertel vor...
a quarter past = Viertel nach...

Examples:

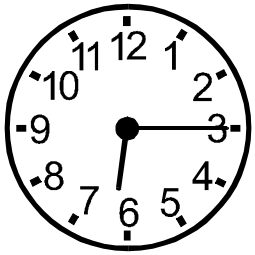

It's a quarter past six.

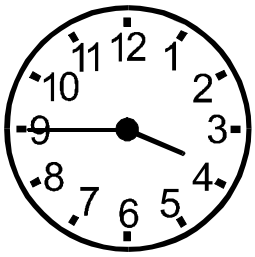

It's a quarter to four .

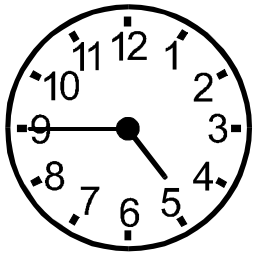

It's __ _____ _____ _____.

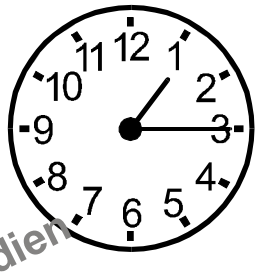

It's __ _____ _____ _____.

© REPO - Lern- und Lehrmedien

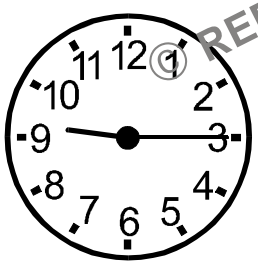

It's __ _____ _____ _____.

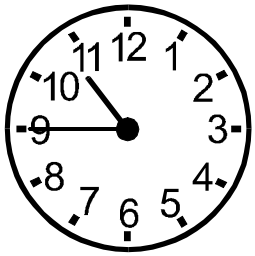

It's __ _____ _____ _____.

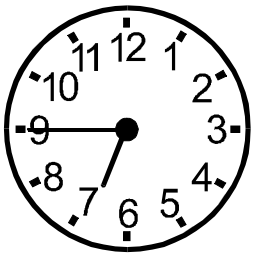

It's __ _____ _____ _____.

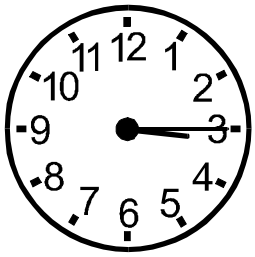

It's __ _____ _____ _____.