Übung 34 Name: _____

Einführung Minus!

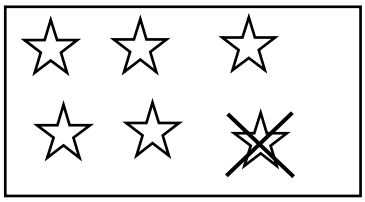

Angegebene Zerlegung als Minusaufgabe schreiben!

6 - 1 = 5

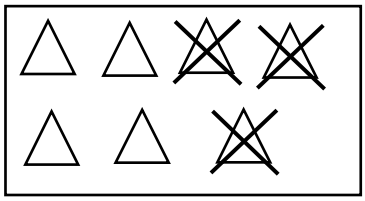

7 - 3 =

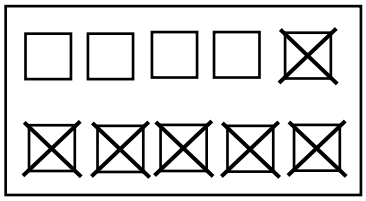

- =

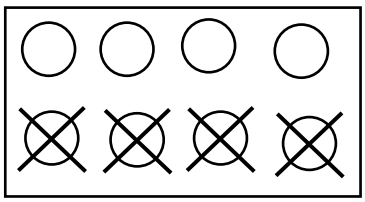

- =

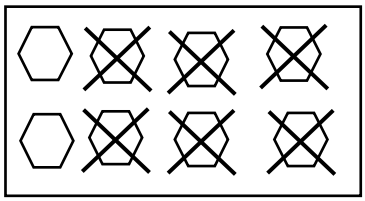

- =

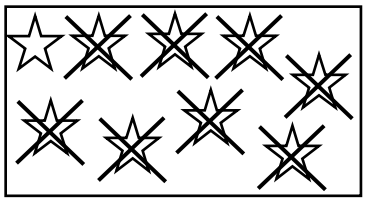

- =

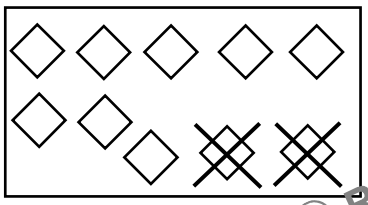

- =

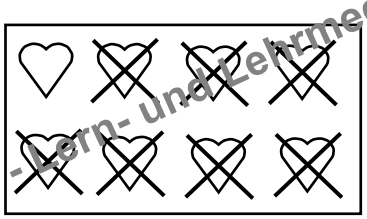

- =

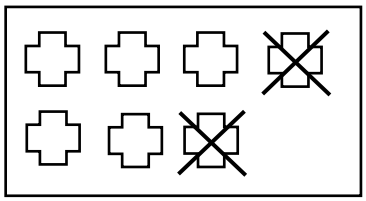

- =

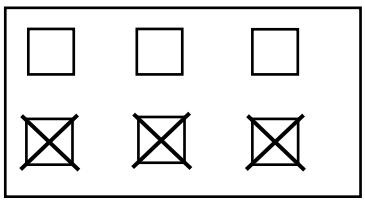

- =

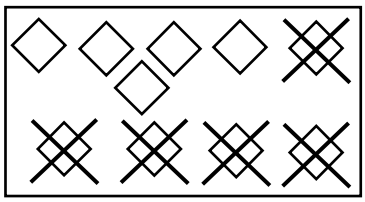

- =

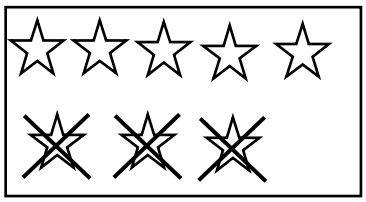

- =

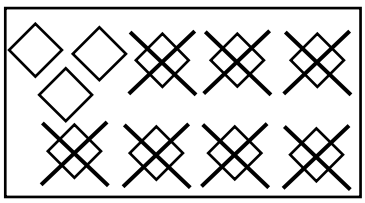

- =

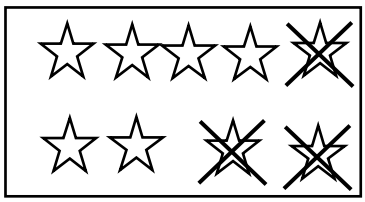

- =

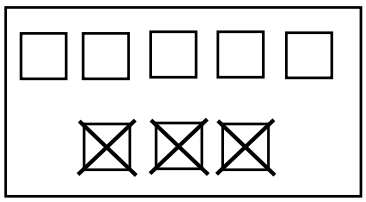

- =

© REPO - Lern- und Lehrmedien