Übung 5

Name: _____

Wo ist weniger < ? Wo ist mehr > ?

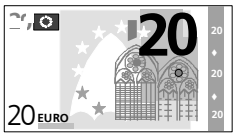

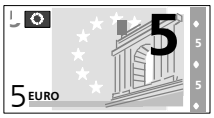

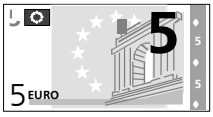

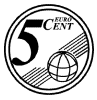

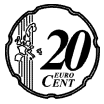

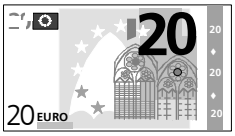

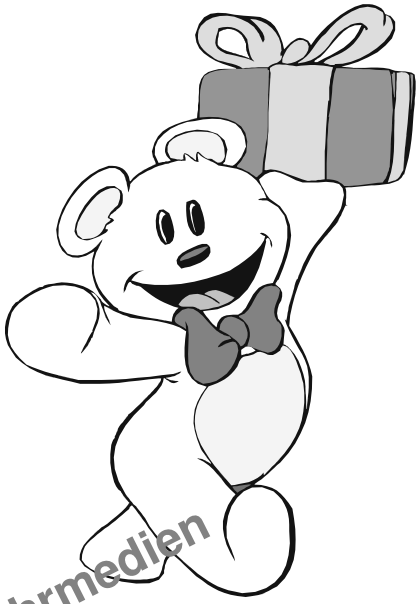

© REPO - Lern- und Lehrmedien

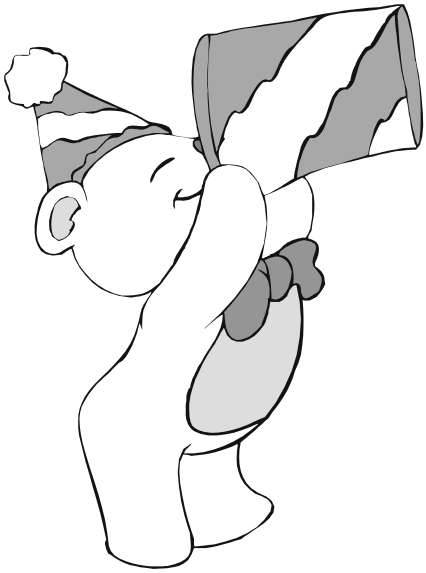

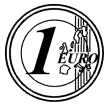

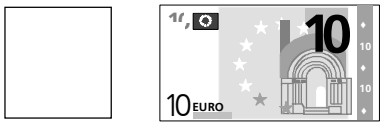

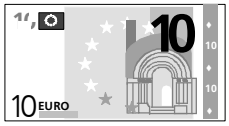

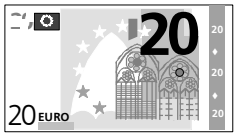

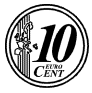

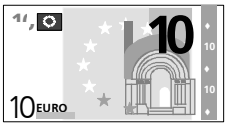