Name: _____

**Übung 45 - Subtraktion**

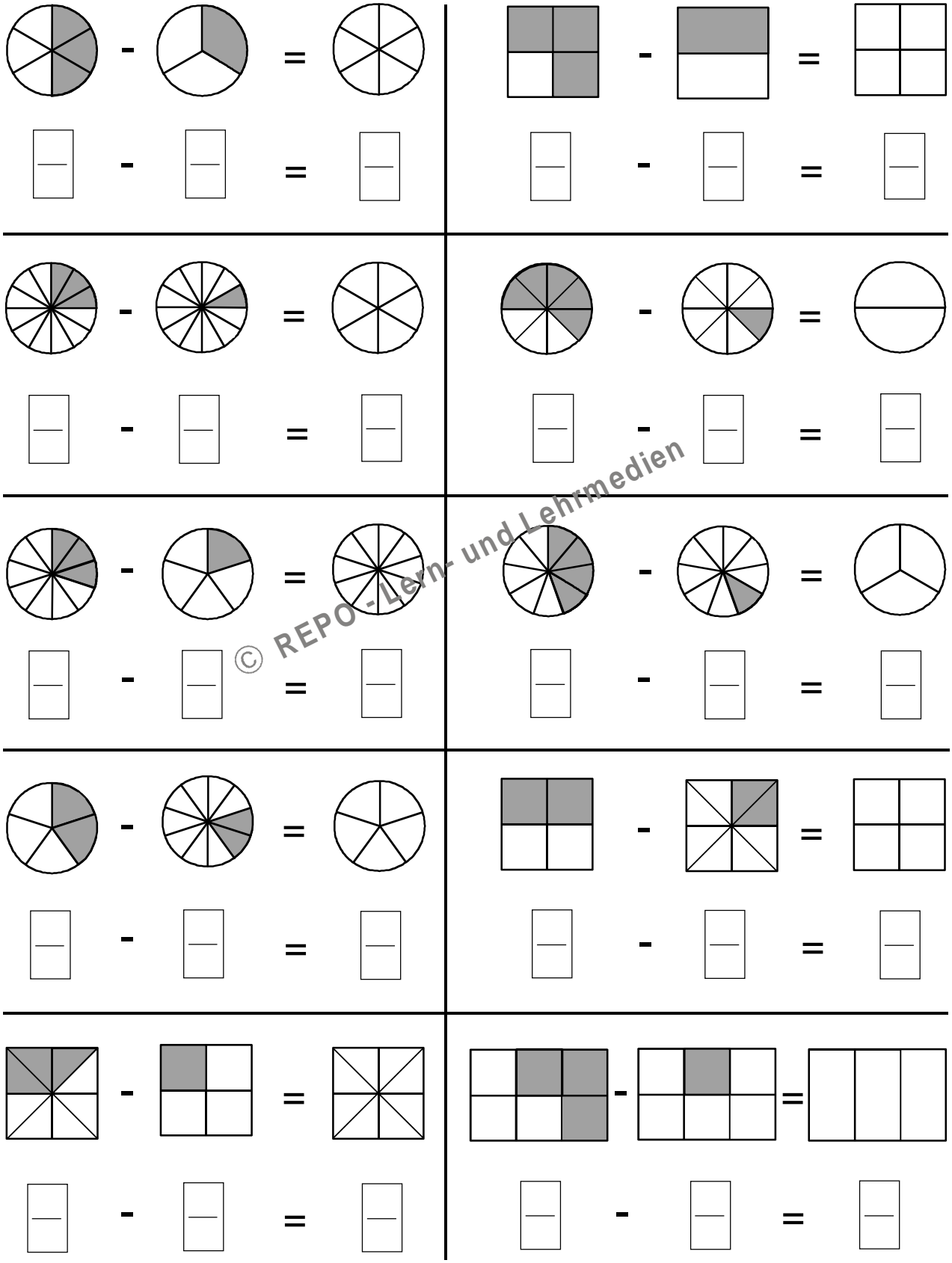

Subtrahiere die dargestellten Brüche. Rechne aus und zeichne den Restbruchteil farbig ein.

© REPO - Lern- und Lehrmedien