**Übung 52**

Name: _____

Zeichne den Stundenzeiger (kleiner Zeiger) **rot** ein und den Minutenzeiger (großer Zeiger) in **blau** ein!

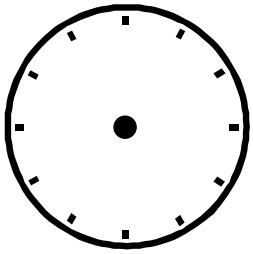

13 Uhr

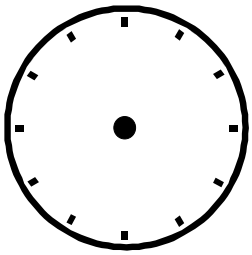

8 Uhr und
30 Minuten

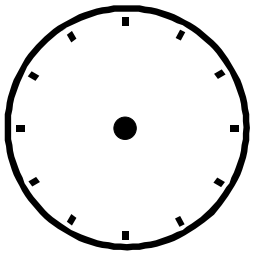

19 Uhr und
45 Minuten

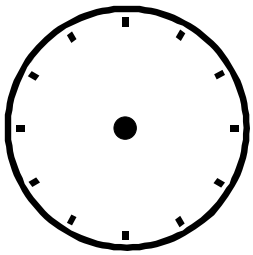

16 Uhr und
15 Minuten

11 Uhr und
30 Minuten

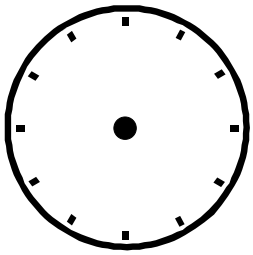

18 Uhr

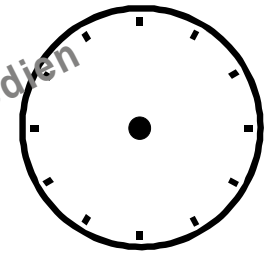

© REPO - Lern- und Lehrmedien

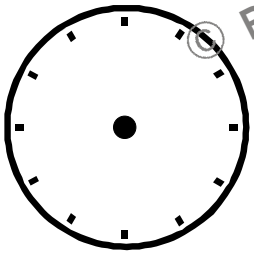

14 Uhr und
15 Minuten

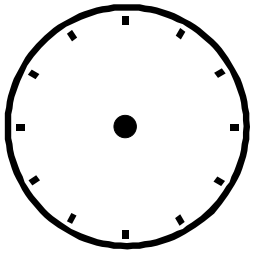

10 Uhr und
45 Minuten

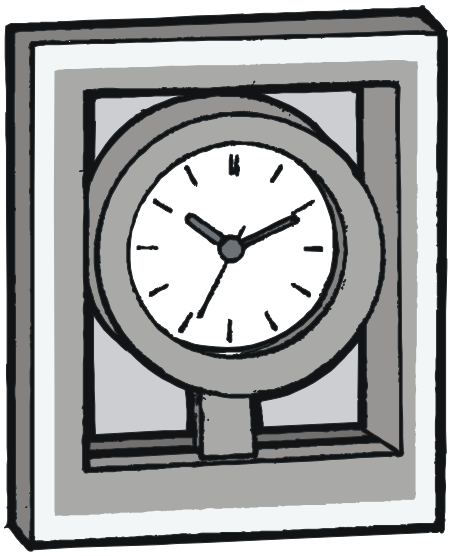