Übung 3

Name: _____

Schreibe in jede Uhr die fehlenden Ziffern an die richtige Stelle!

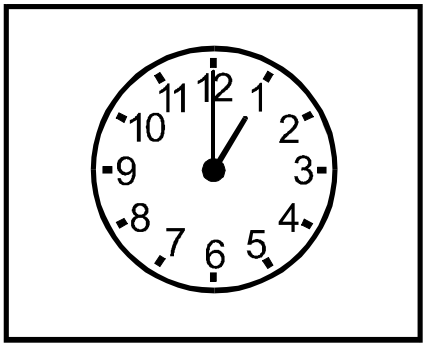

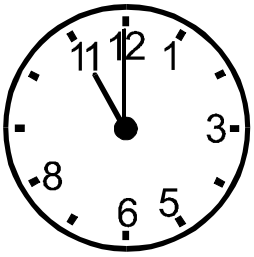

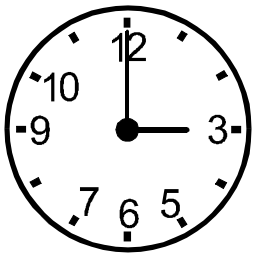

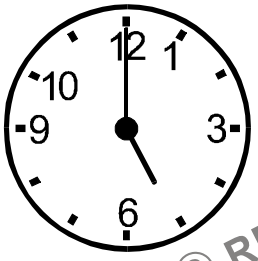

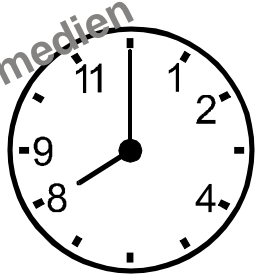

© REPO - Lern- und Lehrmedien

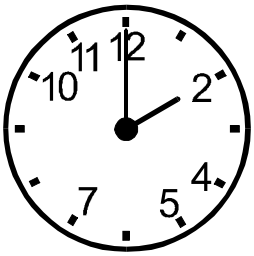

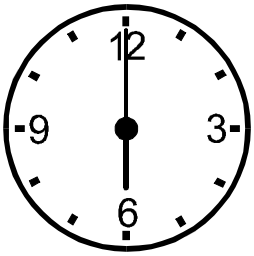