Übung 17

Name: _____

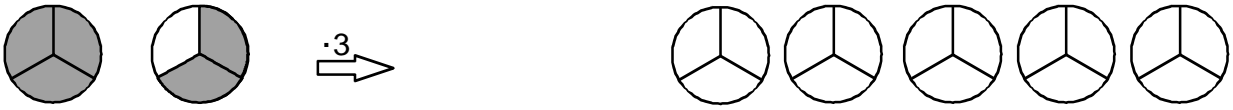

Multipliziere folgende gemischte Zahlen, markiere dein Ergebnis farbig und wandle den unechten Bruch um.

$1\frac{2}{3}$ ·3 ⇨ $\frac{\square}{\square}$ = $\frac{\square}{\square}$

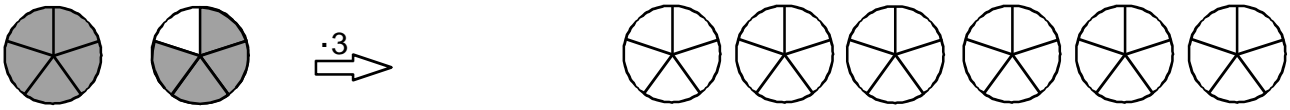

$1\frac{4}{5}$ ·3 ⇨ $\frac{\square}{\square}$ = $\frac{\square}{\square}$

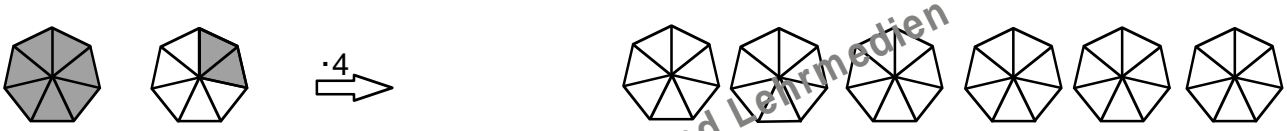

$1\frac{2}{7}$ ·4 ⇨ $\frac{\square}{\square}$ = $\frac{\square}{\square}$

© REPO - Lern- und Lehrmedien

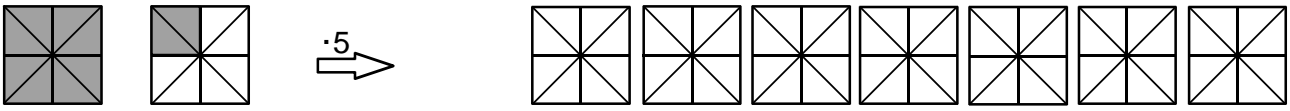

$1\frac{2}{8}$ ·5 ⇨ $\frac{\square}{\square}$ = $\frac{\square}{\square}$

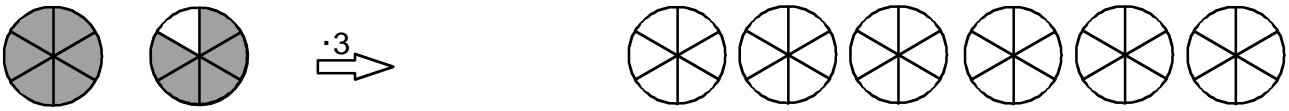

$1\frac{5}{6}$ ·3 ⇨ $\frac{\square}{\square}$ = $\frac{\square}{\square}$